THE ADVENT SCHOOL

WINTER BREAK HOMEWORK ASSIGNMENTS

SESSION (2024-25)

CLASS – IV

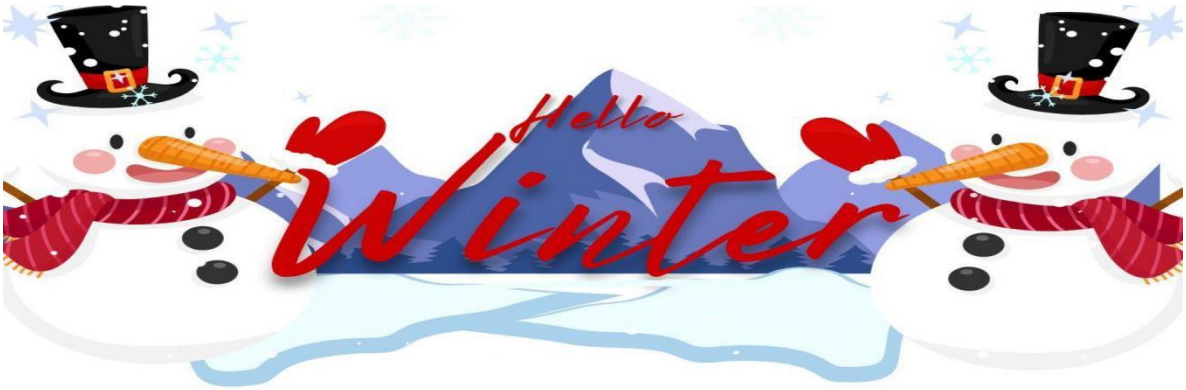

There's nothing better

Than curling up with

a good book and sitting

In front of the fire on

Winter evenings.

ENGLISH

Q1. Punctuate and rewrite the following sentences using capital letters, full stop and question mark.

a. has deepti submitted her project work

_____

b. what a fine day it is

_____

c. kashmir the heaven on the earth is in india

_____

d. india got freedom on august 15 1947.

_____

e. mr. narendra modi is our prime minister

_____

f. delhi chennai mumbai and Kolkata are the largest cities of india.

_____

g. mumbai is the capital of maharashtra

_____

h. delhi is the capital of india

_____

i. where are you going

_____

j. wow we enjoyed a lot

_____

Q2. Join the two sentences using the ‘ and, but, or’.

a. I have a headache. My eyes are watering too.

_____

b. He could go by train. He could go by bus.

c. My mother is going to the market. I am not going with her.

_____

d. These are the vegetables. These are the fruits.

_____

e. Is it my phone ringing? Is it your phone ringing?

_____

f. The teacher walked into the class. All the students stood up.

_____

g. He wanted to have a kulfi. He had a sore throat.

_____

h. Is it an aeroplane? Is it a bird?

_____

i. She did not come to school. She was unwell.

_____

Q3. Fill in the blanks in the sentences with suitable interjections.
(Hello!, Wow!, Hush!, Oh!, Hurrah!, Alas!,)

a. _____I am Kareena.

b. _____ The shop is on the fire.

c. _____We won the match.

d. _____ What a presentation?

e. _____The little baby is sleeping.

f. _____ He lost the match.

हिन्दी

1. दिए गए शब्दों के शुद्ध रूप लिखिए।

(क) चलाक _____ **(च)** ईधर _____

(ख) दुध _____ **(छ)** प्रतिक्षा _____

(ग) दिवार _____ **(ज)** उपर _____

(घ) उज्वल _____ **(झ)** इसलीए _____

(ड़) पुज्य _____ **(ञ)** क्योंकी _____

2. नीचे दिए गए वाक्यों में उचित विराम चिह्न लगाइए।

(क) आप बाज़ार से फल सब्जियां दवाई कपड़े सभी कुछ ले आना

(ख) क्या आप दिवाली मेला देखने जाएंगे

(घ) वाह मेरी नई पोशाक आ गई

(ड़) आप बाजार कब जाएंगे

(च) आप किस विद्यालय में पढ़ते हैं

3. निम्नलिखित विषयों में से किसी एक पर अनुभव के आधार पर लेख(70-80 शब्दों में) लिखिए।

(क) विद्यालय में पहला दिन

अथवा

(ख) किसी स्थान की अविस्मरणीय यात्रा

MATHS

Q1. Find the perimeter of the triangles having the following sides.

a. 4 cm, 6 cm, 5 cm

b. 6.5 cm, 7 cm, 8 cm

c. 9 cm, 3 cm, 2 cm

Q2. Find the perimeter of squares whose one side is given below.

a. 15 m

b. 12.4 cm

c. 6 m

Q3. Find the perimeter of rectangle having the following sides.

a. Length = 5 cm, breadth = 3 cm,

b. Length = 9 cm, breadth = 4 cm,

c. Length = 7.5 cm, breadth = 4.5 cm,

Q4.

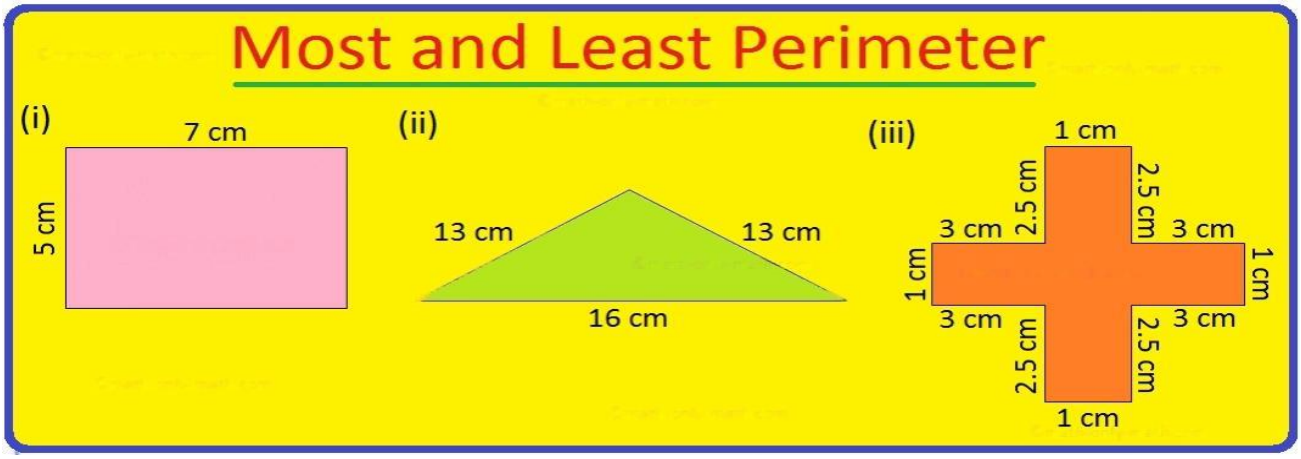

Which of the figures given below have the most and least perimeter?

Q5. Solve the following.

a. The length of a rectangle field is 200 m. If its perimeter is 700 m, find its breadth.

b. The sides of a triangular park are 14 m, 17 m and 20 m. Find its perimeter

Q6.

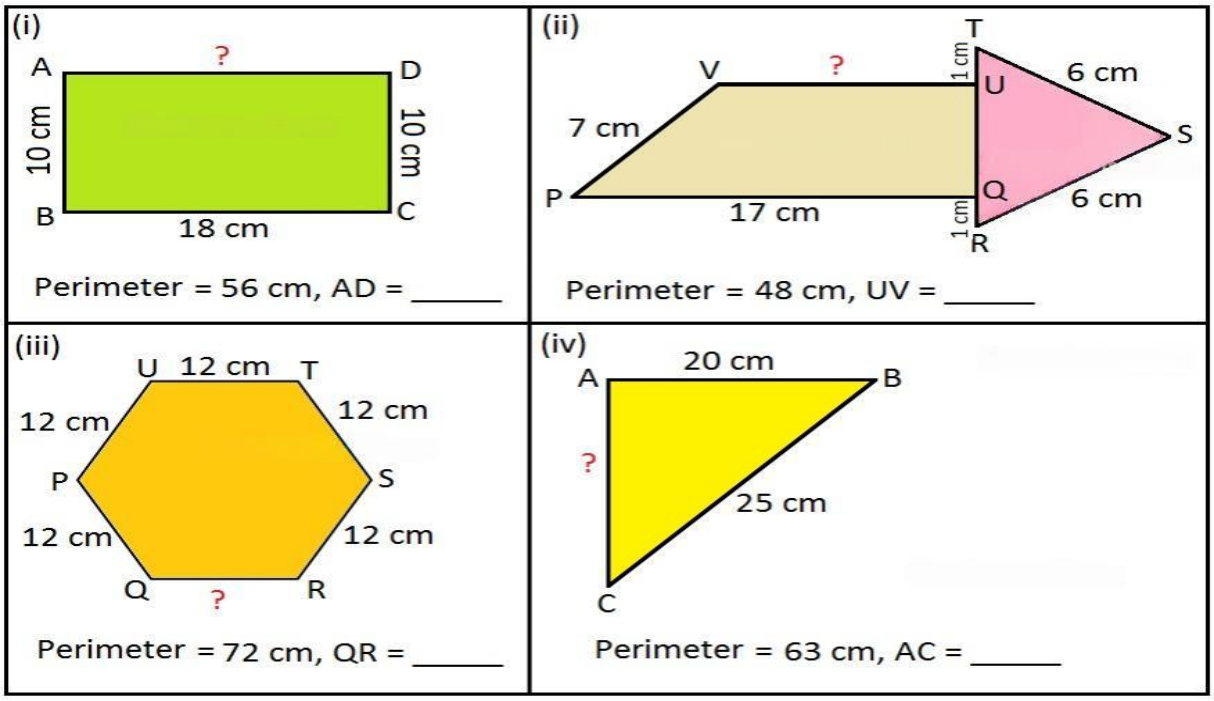

Find the unknown sides of the given figure:

Q7.

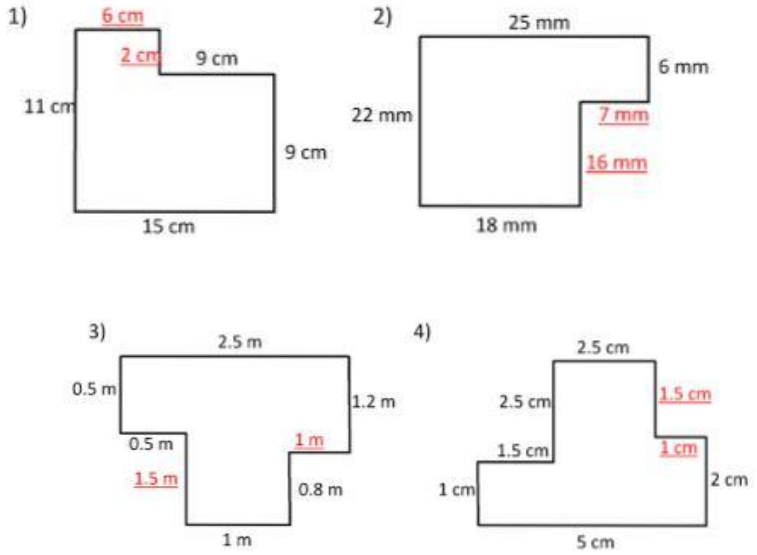

Find perimeter of given shapes:

Q8. Find the area of a square whose side length is 7 cm.

Q9. Learn tables 11 to 20

EVS

Q1. Name the harvest festival celebrated in the following states.

a. Assam .....

b. Odisha .....

c. Maharashtra .....

d. Punjab .....

e. Tamil Nadu .....

Q2. Name the special food item prepared during these festivals.

a. Onam .....

b. Christmas .....

c. Holi .....

d. Eid.....

e. Bihu.....

f. Pongal .....

Q3. Paste two pictures each of national and religious festivals.

Q4. Answers in one word or one sentence.

a. What was David's idea about eating and having fun together?

_____

b. In which state was Bihu being celebrated?

_____

c. What is the meaning of Uruka?

_____

d. Why were the children not able to pay attention to the lesson in the class?

_____

e. Why did the children want to have a class party?

_____

f. What is tao?

_____

Q5. Map work:

- On the world map, identify all seven continents and five oceans
- Color each continent using a different color
- Color all oceans in shades of blue
- Label all continents and oceans in CAPITAL letters

Questions:

a. Name the seven continents from largest to smallest.

b. Which is the largest ocean in the world? What continents does it touch?

c. Name the continent that lies entirely in the Southern Hemisphere.

d. Which ocean lies between North America and Europe?

e. What continents does the Equator pass through?

f. Which is the smallest ocean in the world?

g. Name the only continent that stretches across all four hemispheres.

h. Which ocean surrounds Antarctica?
